TEOREMA PYTHAGORAS

Hitung panjang sisi segitiga yang di beri nama!

1.

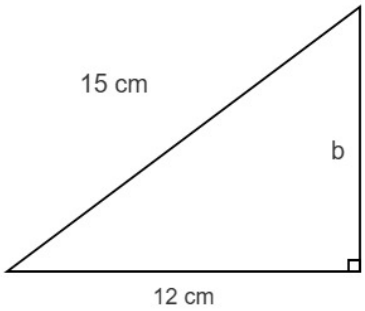

2.

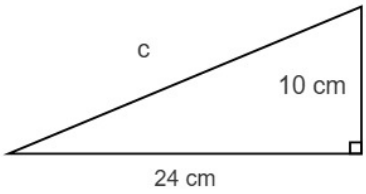

3.

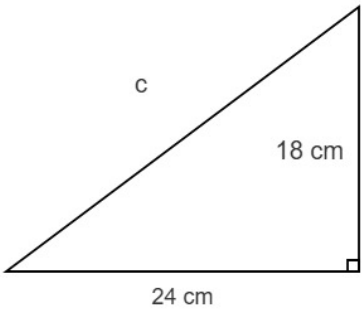

4.

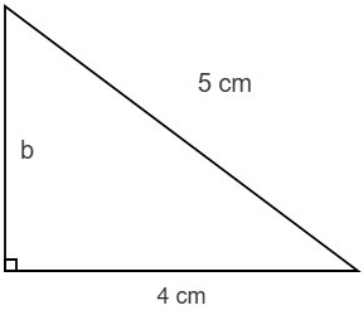

5.

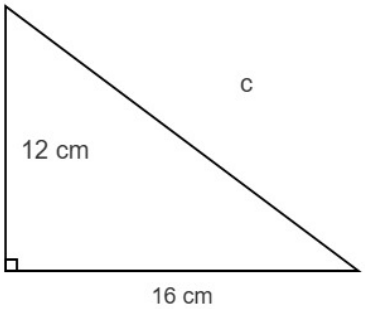

6.

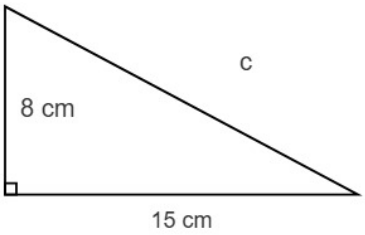

7.

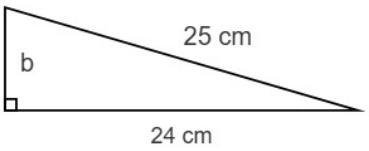

8.

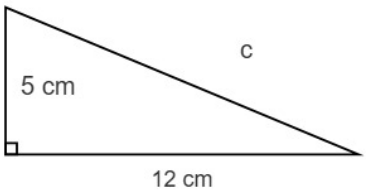

9.

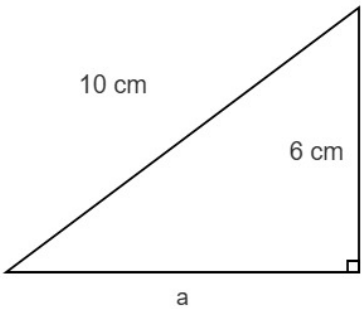

Nama : _____

Kelas : _____

Nilai

Dapatkan soal dan ringkasan materi gratis di www.lembarsoal.com

Kunci Jawaban:

1. 9 cm
2. 10 cm
3. 18 cm
4. 3 cm
5. 12 cm
6. 8 cm
7. 7 cm
8. 5 cm
9. 8 cm